True or False?

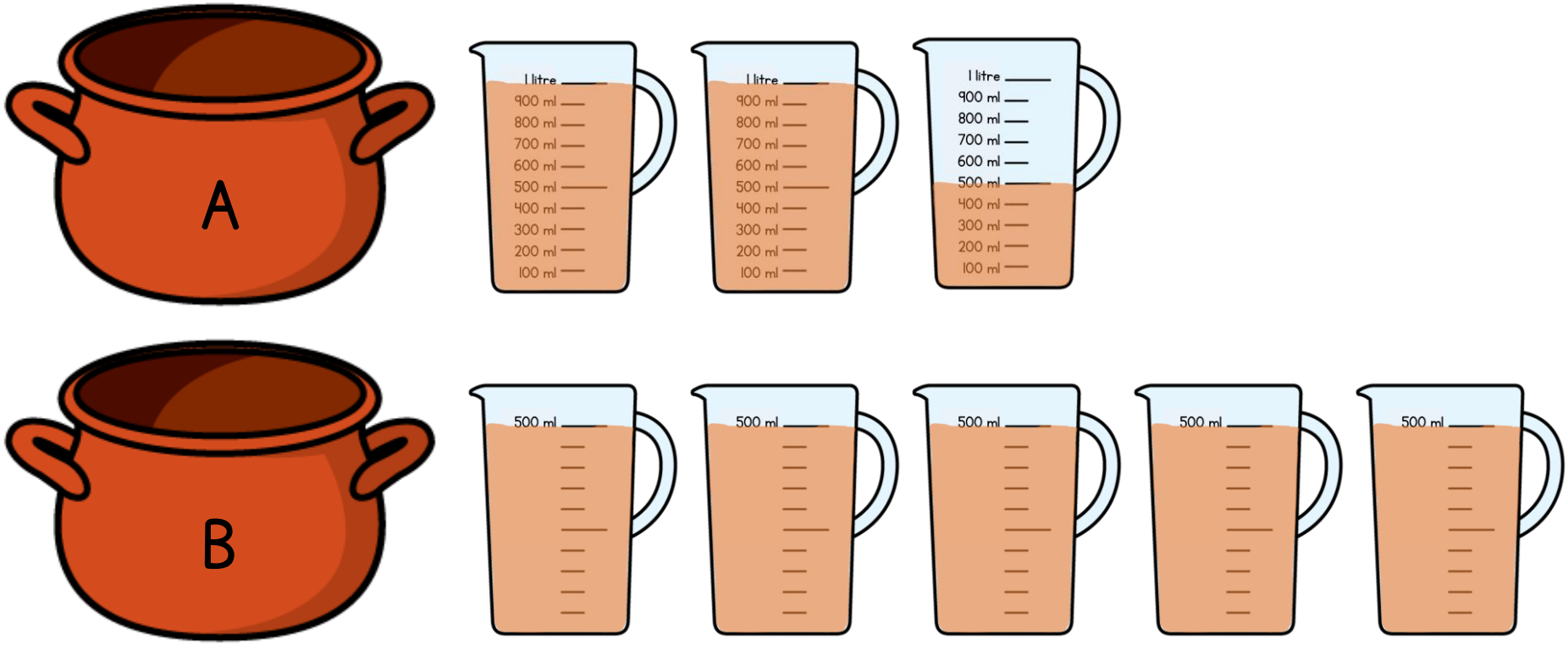

The jugs show the capacity of each pot.

Pot B has a greater capacity.

White Rose Maths

True or False?

False

The capacity of each pot is the same because the jugs have different capacities.

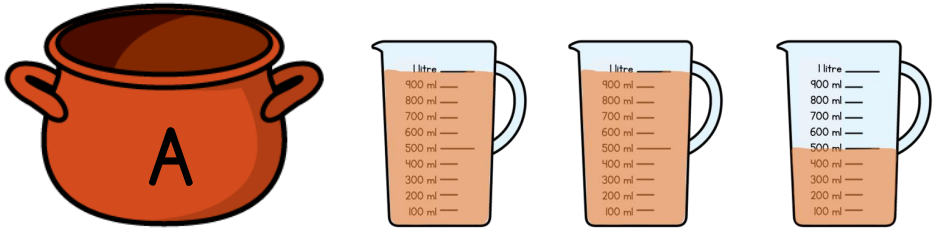

1 litre + 1 litre + 500 ml = 2 l and 500 ml

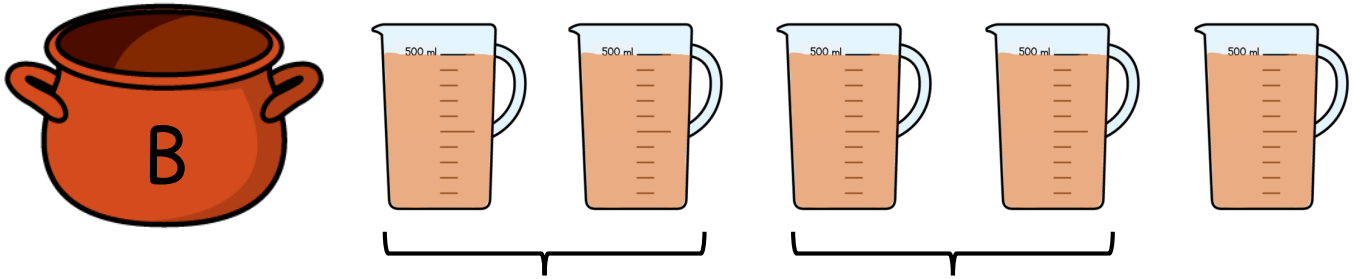

1 litre + 1 litre + 500 ml = 2 l and 500 ml